Subtraction Word Problems

Aim - To solve subtraction word problems.

1.

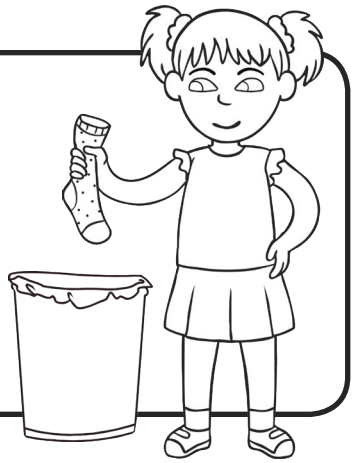

Miss Arthur has 37 pairs of socks. She throws some pairs away. There are 19 pairs left. How many pairs did she throw away?

2.

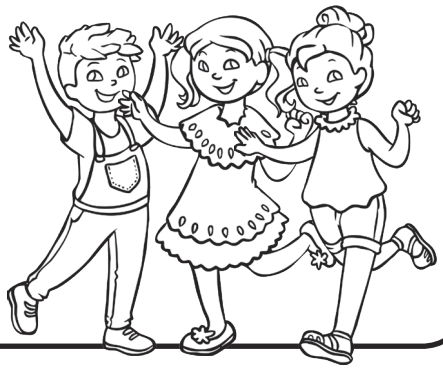

There are 58 children at a party. 12 children do not join in with the game. Half way through, 17 children leave the game. How many children are left playing?

3.

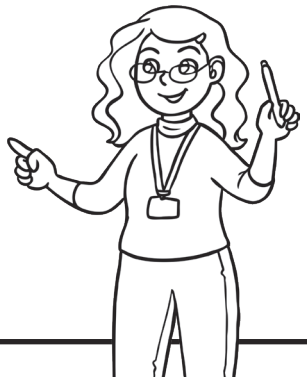

A teacher has 95 pencils in a cupboard. She gives out 28 to the new children in her class, puts 34 in a tray and the rest back in the cupboard. How many are put back in the cupboard?

4.

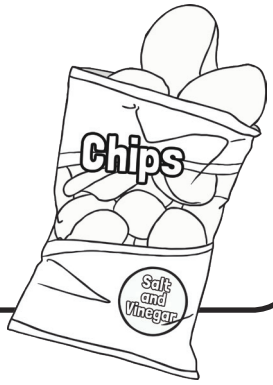

Janine buys a packet of chips for 55c. She paid with a 50c and 20c coin. How much change will she get?

5.

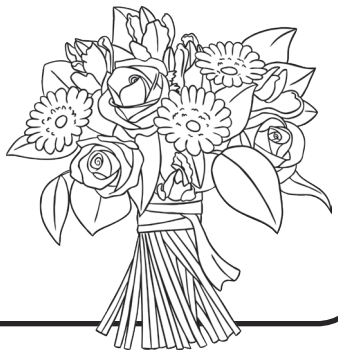

A florist has 72 roses. In one day, 33 are sold and 13 are thrown away. How many are left?

6.

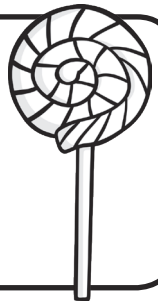

Marcel has 48 lollies. He shares 23 between his friends and eats 9. How many does he have left?

7.

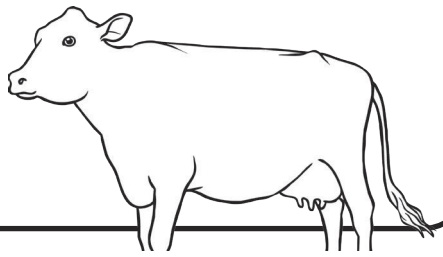

A farmer has 84 cows. He takes 36 to a new paddock and 17 to a barn. How many are left behind?

8.

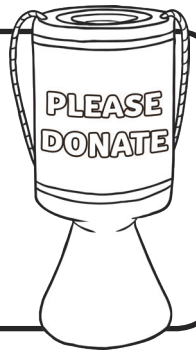

A class has a target of raising $100 for a local charity. So far, they have raised $49, and another $29 is promised. How much more do they need to raise to reach their target?

9.

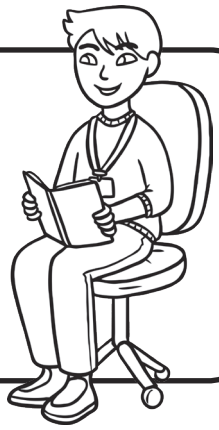

Two teachers have 94 books to mark. One has marked 36 and the other has marked 27. How many books are left to mark?

10.

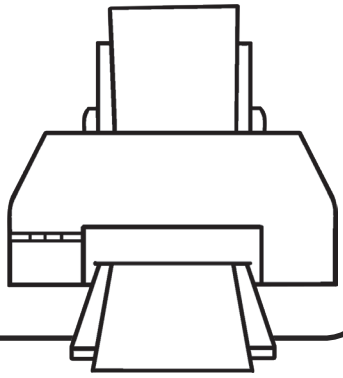

A teacher prints 64 copies of a worksheet. At the end, the teacher finds there are 17 left unused and 28 have been handed in to mark. How many of the worksheets are missing?

Subtraction Word Problems **Answers**

1. Miss Arthur has 37 pairs of socks. She throws some pairs away. There are 19 pairs left. How many pairs did she throw away?
   18

2. There are 58 children at a party. 12 children do not join in with the game. Halfway through, 17 children leave the game. How many children are left playing?
   29

3. A teacher has 95 pencils in a cupboard. She gives out 28 to the new children in her class, puts 34 in a tray and the rest back in the cupboard. How many are put back in the cupboard?
   33

4. Janine buys a packet of chips for 55c. She paid with a 50c and 20c coin. How much change will she get?
   15c

5. A florist has 72 roses. In one day, 33 are sold and 13 are thrown away. How many are left?
   26

6. Marcel has 48 lollies. He shares 23 between his friends and eats 9.
   How many does he have left?
   16

7. A farmer has 84 cows. He takes 36 to a new paddock and 17 to a barn. How many are left behind?
   31

8. A class has a target of raising $100 for a local charity. So far, they have raised $49, and another $29 is promised. How much more do they need to raise to reach their target?
   $22

9. Two teachers have 94 books to mark. One has marked 36 and the other has marked 27. How many books are left to mark?
   31

10. A teacher prints 64 copies of a worksheet. At the end, the teacher finds there are 17 left unused and 28 have been handed in to mark. How many of the worksheets are missing?
    19